AL KHOZAMA INTERNATIONAL SCHOOL, DAMMAM

B.E.S.T. Group of Schools, K.S.A.

Mathematics

Grade 3

Worksheet 1

1.which of these combinations of the weights will be equal to 1 kg? Choose ALL correct Answer

A. 200g,300g,200g,100g
B. 300g,100g,200g,400g
C. 200g,100g,500g,300g
D. 400g,100g,400g,100g

2.Fill in the blanks:-

A. 7,839g= _____kg and _____g
B. 8kg 450g= _____g
C. 5kg 816g= _____g
D. 3,542g= _____kg and _____g

3.The capacity of the jug is equal to the capacity of 4 glasses, the capacity of the pot is equal to the capacity of 2 jugs, the capacity of pot is equal to the capacity of how many glasses?_____

4.

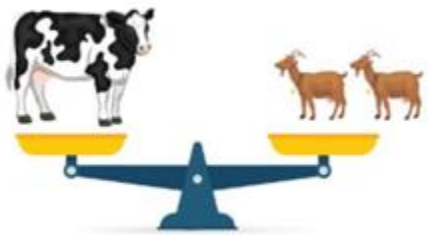

Write True or False

A. The cow is lighter than one goat.
B. The weight of the cow is equal to weight of the two goats.

5.Circle all the weights that add up to 1L.

A.200mL B.300mL C.100mL D.450mL E.150mL F.500mL

6.Convert:-

A. 8kg	B.6500g
C.5L 500mL	D.7L

7.Draw and color the measuring jar to show the correct amount of water.

A. 500mL

B.1L

8. Fill in the Blanks:-

A. _____ is the unit of weight used to measure heavy object.

B. An amount of water that a container can hold is called _____

9.Write if True or False.

A. 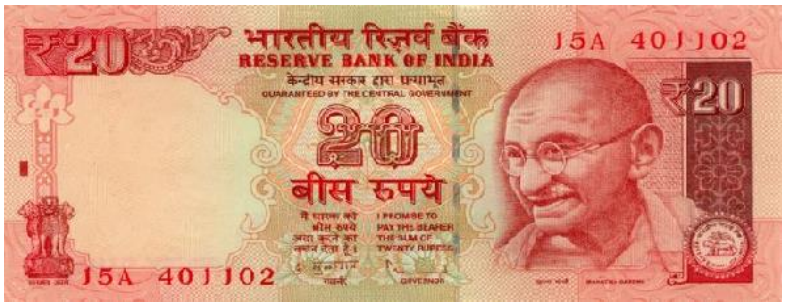

₹200

B. 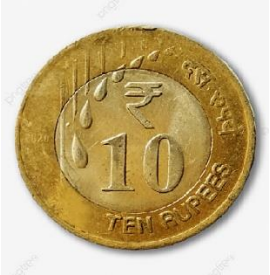

₹10

10. Convert:-

A. ₹7	B. 250p

11. Match the Following

₹6	₹10.50
1050p	₹8.50
805p	600p

12. The cost of a ball is ₹49, What is the cost of 4 such balls?

13. At the end of every week, Riya deposits ₹200 into her account. How much money will she have her account after 6 weeks?

14. Jhon buys 3 pencils, a lunch box and 2 pairs of shoes. How much change does he get back in each case? *Show your work*

Item	Pencil	Lunch box	Pair of Shoes
cost	₹15	₹120	₹250

A. If he pays with two ₹500 notes.
B. If he pays with four ₹200 notes.

15.Fill in the blanks:-

A. ₹200+₹5+50p+_____+₹250= ₹461
B. ₹20+₹45+50p+50p+____+₹24= ₹100
C. ₹100+₹50+₹49+_____+₹100= ₹300.50

Worksheet-2

1) Circle these dates on calendar.

A.27 december

B.9 december

December 2022

Sun	Mon	Tue	Wed	Thu	Fri	Sat
				1	2	3
4	5	6	7	8	9	10
11	12	13	14	15	16	17
18	19	20	21	22	23	24
25	26	27	28	29	30	31

2) Read the time on clock and write it.(Half past, quarter to , quarter past)

A.

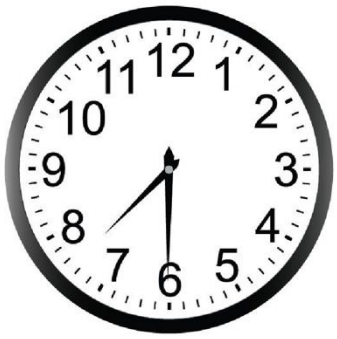

B.

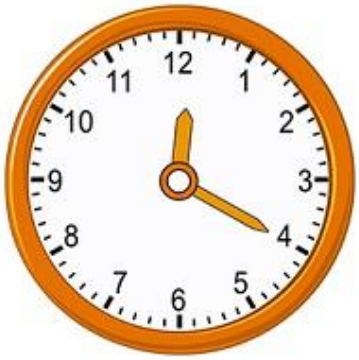

3)_____ is the 8th calendar month

4) 60 minutes= ____ hours

5) 120 hours =_____days

6) on the timeline mark the sports events that happened during the week

Monday-Football
Wednesday-cricket
Thursday-hockey
Sunday-Table tennis

7) Match the following

A. Leap year	A.168 hours
B.24 hours	B.18:00
C. February	C.1 day
D. 7 days	D.28 or 29 weeks
E. 6:00 pm	E.366 days

8) Convert the time given in 12- hour format to the 24-hour format.

A.8:00 am = _____ B. 5:00 pm= _____

c.12:00 am=_____ D. 10:00 pm=_____

9) sam travelled from one city to another in 6 days.how many hours did it take her to travel between the cities?

10) Riya slept for 6 hours during the day.how many minutes did she slept?

11)Draw the minute hand and hour hand to show

A.quarter to 10

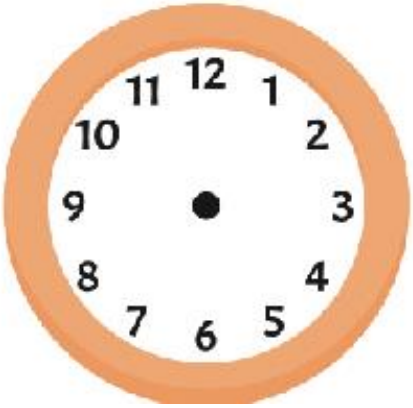

B.half past 4

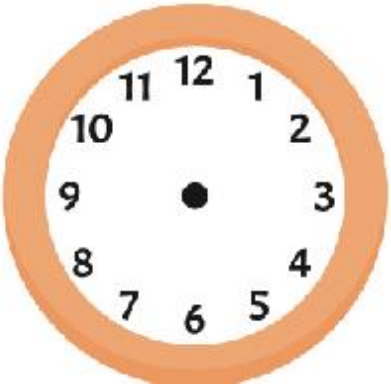

C. quarter past 2 **D.12:00 o'clock**

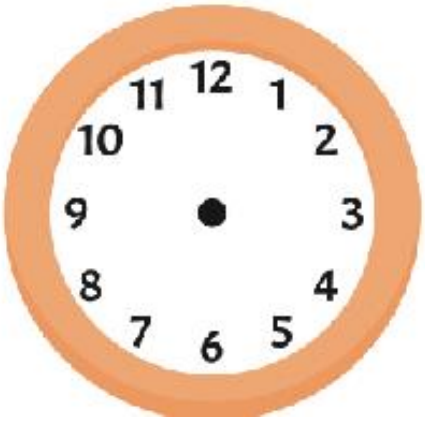

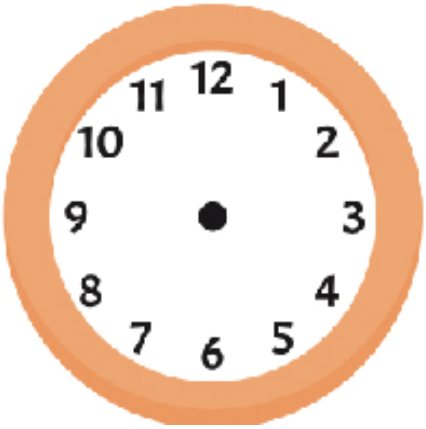

12)The date of birth on birth certificate is 25-2-2010 what will be the age of the person in the year 2022?

13) if the person is 5 years old in 2015, what is the birth year?

14)) how many total days are there in march ,April and may?

15)

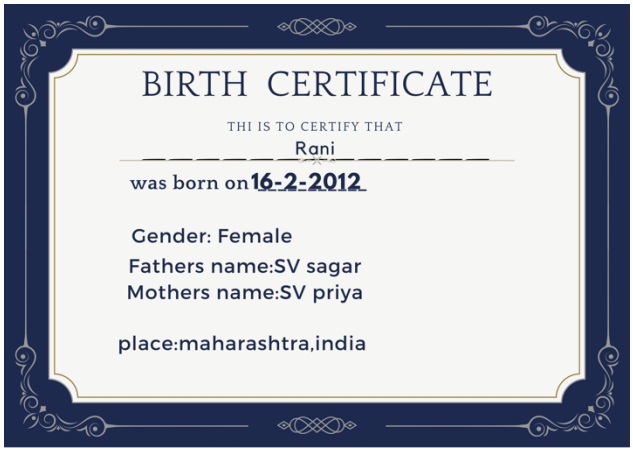

Look at the birth certificate and fill in the blanks.

A. The date of birth of the child is _____

B. Rani was born in Delhi_____(TRUE/FALSE)